What is a Fraction?
Jensenmath.ca

Instructions: Use the lesson video (https://youtu.be/NnWvhwT6Tno?si=NoE7UuO3yHPbwnsL) to complete the following notes. After you have filled out the notes, complete the practice questions.

Notes

When something is broken up into parts, a fraction shows how many of the parts you have. A fraction looks like this:

$$\frac{\#}{\#}$$

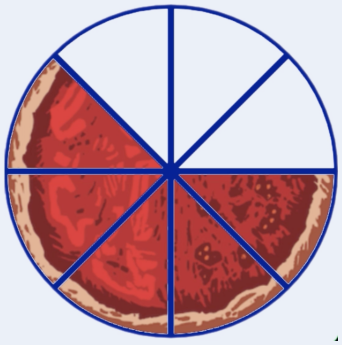

If you had a pizza cut in to 8 slices, and then you at some of it. A fraction could be used to describe how much pizza is left.

$\frac{\quad}{\quad}$

Example 1:

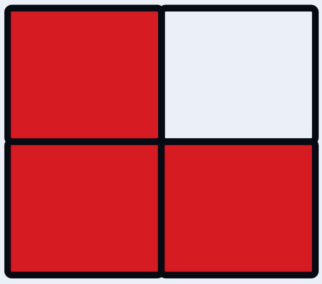

What fraction of the shape is shaded?

$\frac{\quad}{\quad}$

Example 2:

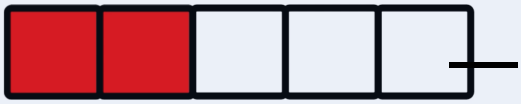

What fraction of the shape is shaded?

Example 3:

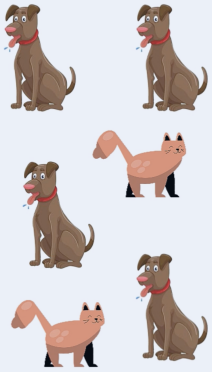

What fraction of the animals are dogs?

Practice Questions

Example 1: What fraction of each shape is shaded?

a)

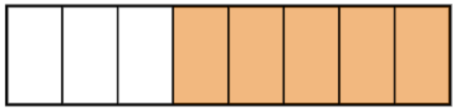

b)

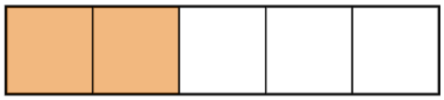

c)

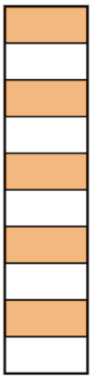

d)

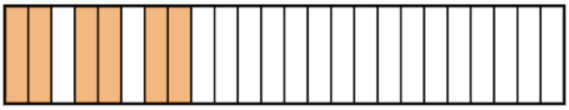

e)

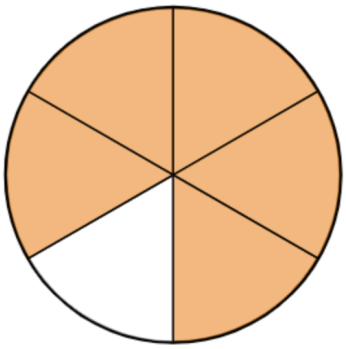

f)

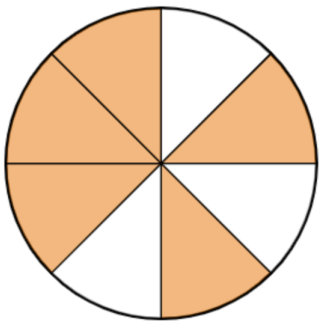

g)

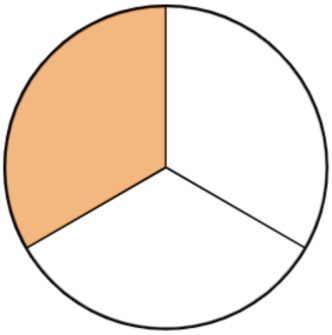

h)

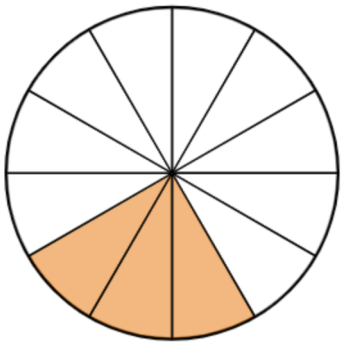