**L4 – Using Trig to Solve for Angles** Unit 3
MPM2D
*Jensen*

**Part 1: Inverse Trig Functions**

sin, cos, and tan are trig functions that take _____ as an input and then give a _____ as an output.

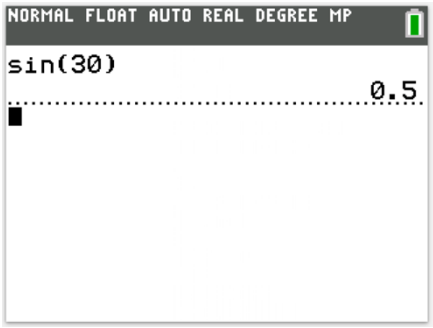

For example, if you have a right triangle with a reference angle of $30°$, you can get your calculator to tell you what the ratio of the opposite side to the hypotenuse should be using the sine function.

$\sin^{-1}$, $\cos^{-1}$, and $\tan^{-1}$ are inverse trig functions that take _____ as an input and give an _____ as an output.

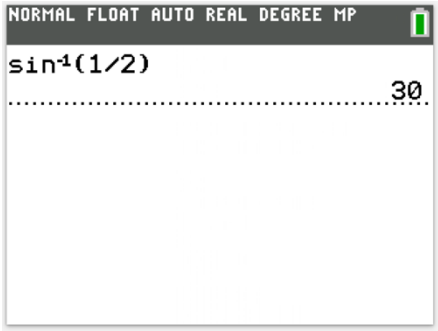

For example, if we knew the ratio of the opposite side to the hypotenuse, from some reference angle $\theta$, in a right triangle was $\frac{1}{2}$, we could solve for $\theta$ using the inverse sine function:

*This would be read as, "the inverse sine of 1 over 2 is $30$ degrees."*

**Notes before continuing…**

The -1 in $\sin^{-1}$, $\cos^{-1}$, and $\tan^{-1}$ is not an exponent, it is a notation that indicates it is an inverse function NOT a reciprocal function.

Inverse means OPPOSITE.

sin and $\sin^{-1}$ are inverse functions that perform opposite operations just like adding and subtracting.

**Part 2: Using Inverse Trig Functions to Solve for Angles**

**Example 1:** Solve for angle $\theta$

**a)** $\sin\theta = \frac{10}{27}$

**b)** $\cos\theta = 0.25$

**Example 2:** Find the measure of the indicated angle in each diagram

***Note:*** *When using SOHCAHTOA to solve for an angle in a right triangle, choose carefully which inverse trig ratio to use based on which side lengths are given. Label the opposite, adjacent, and hypotenuse from the desired angle to help choose correctly.*

**a)**

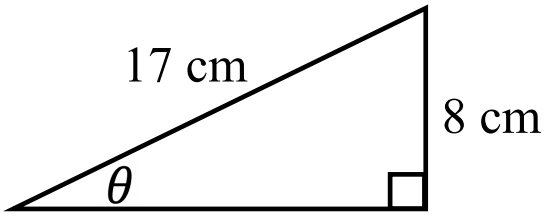

Solve for $\theta$

**b)**

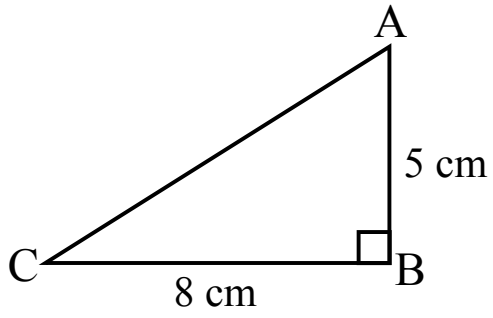

Solve for $\angle A$

**c)**

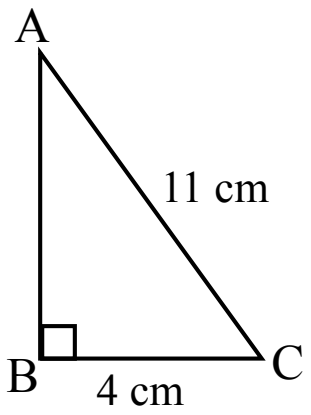

Solve for $\angle C$

**d)**

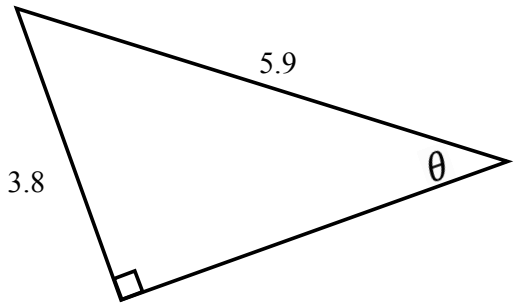

Solve for $\theta$

**<u>Part 3: Solving a Triangle</u>**

Solving a triangle is to calculate all of its unknown angle and side measures.

**Example 3:** Solve each of the following triangles

**a)**

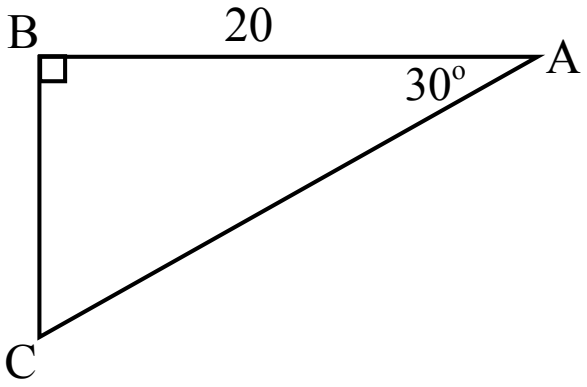

Solve $\Delta ABC$

**b)**

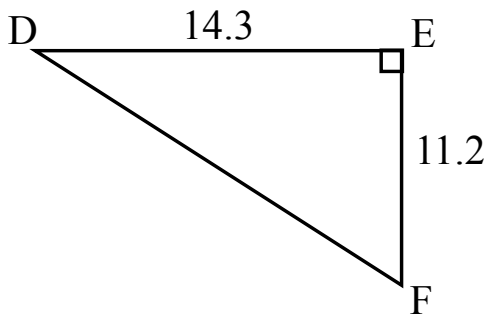

Solve $\Delta DEF$